Cambridge Assessment International Education

# Cambridge IGCSE™

| CANDIDATE NAME | |
|---|---|

| CENTRE NUMBER | | | | | | CANDIDATE NUMBER | | | | |
|---|---|---|---|---|---|---|---|---|---|---|

**CAMBRIDGE INTERNATIONAL MATHEMATICS** **0607/62**

Paper 6 Investigation and Modelling (Extended) **October/November 2023**

**1 hour 40 minutes**

You must answer on the question paper.

No additional materials are needed.

**INSTRUCTIONS**

- Answer both part **A** (Questions 1 to 4) and part **B** (Questions 5 to 7).
- Use a black or dark blue pen. You may use an HB pencil for any diagrams or graphs.
- Write your name, centre number and candidate number in the boxes at the top of the page.
- Write your answer to each question in the space provided.
- Do **not** use an erasable pen or correction fluid.
- Do **not** write on any bar codes.
- You should use a graphic display calculator where appropriate.
- You may use tracing paper.
- You must show all necessary working clearly, including sketches, to gain full marks for correct methods.
- In this paper you will be awarded marks for providing full reasons, examples and steps in your working to communicate your mathematics clearly and precisely.

**INFORMATION**

- The total mark for this paper is 60.
- The number of marks for each question or part question is shown in brackets [ ].

This document has **16** pages. Any blank pages are indicated.

DC (CJ/FC) 318330/2
© UCLES 2023

Answer **both** parts **A** and **B**.

## A INVESTIGATION (QUESTIONS 1 TO 4)

### CLOCK HANDS (30 marks)

You are advised to spend no more than 50 minutes on this part.

This investigation looks at the angle between the hands of a clock at different times of day.

You should **not** measure angles from the clock diagrams.

In this investigation:

- the hour hand is labelled *H*
- the minute hand is labelled *M*
- the hands of the clock rotate clockwise in the direction shown
- the *clockwise angle* between the two hands is shown on the clock.

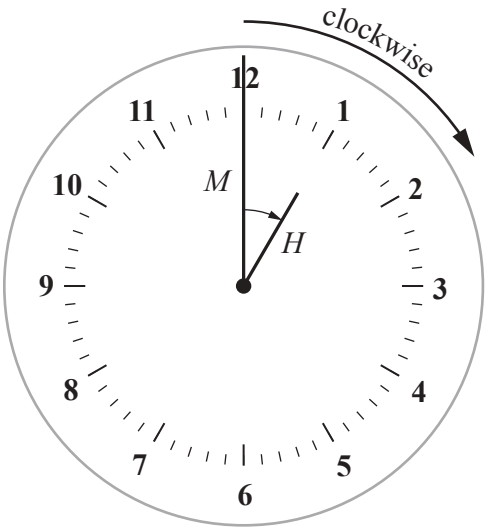


**1** **(a)** The clock shows the time 1.00 am.
In one hour, hand *H* rotates clockwise from one number to the next number.
For example, from 1.00 am to 2.00 am hand *H* rotates from 1 to 2.

Show that hand *H* rotates 0.5° in one minute.

[2]

**(b)** In one hour, hand *M* rotates through a full circle.

Show that hand *M* rotates 6° in one minute.

[1]

**2** $m$ is the number of minutes after the last hour.
In this question the last hour is 1.00 am.

<u>Examples</u>
At 1.10 am, $m = 10$.
At 1.45 am, $m = 45$.

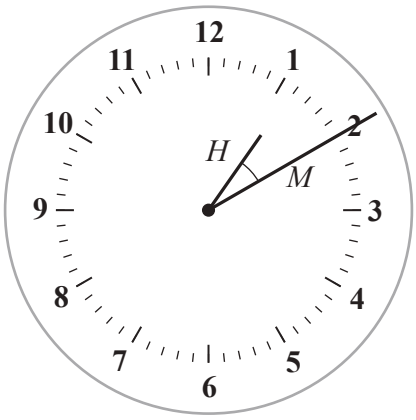


**(a)** This clock shows the time 1.10 am.

Show that the clockwise angle from hand $H$ to hand $M$ at 1.10 am is 25°.

[2]

**(b)**

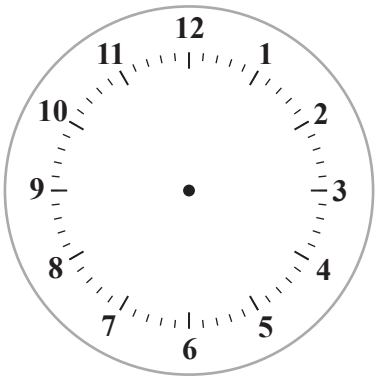

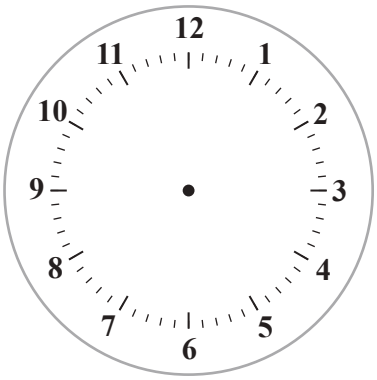

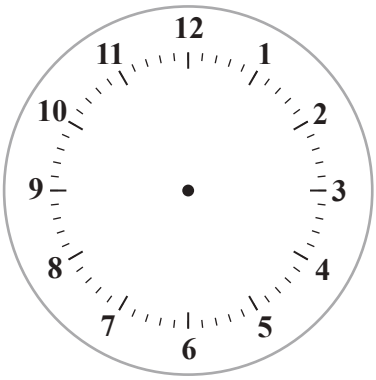

Complete the table.
You may use the clock diagrams to help you.

| Number of minutes after the last hour ($m$) | Angle rotated since 1.00 am in degrees | | Clockwise angle between the hands in degrees |
|---|---|---|---|
| | Hand $H$ angle | Hand $M$ angle | |
| 6 | | | |
| 7 | | | 8.5 |
| 8 | | | |
| 9 | | | |
| 10 | | | 25 |

[4]

**(c)** Find an expression, in terms of $m$, for the clockwise angle between the hands when the last hour is 1.00 am.

..... [2]

**(d)** Find how many minutes and seconds after 1.00 am the clockwise angle is 270°.
Give your answer correct to the nearest second.

..... minutes ..... seconds [4]

**3** In this question the last hour is 2.00 am.

**(a)**

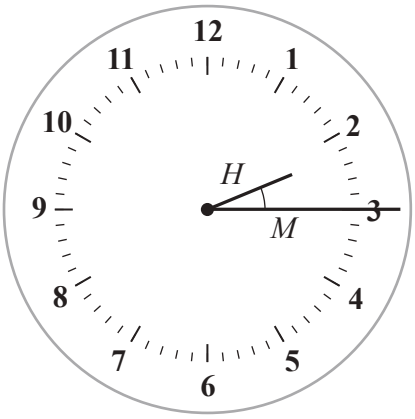

This clock shows the time 2.15 am.

Show that the clockwise angle between the hands is 22.5°.

[1]

**(b)**

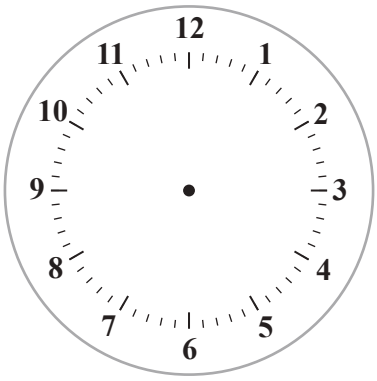

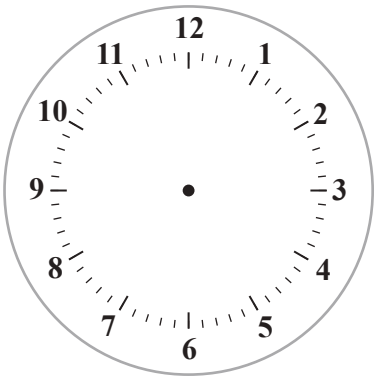

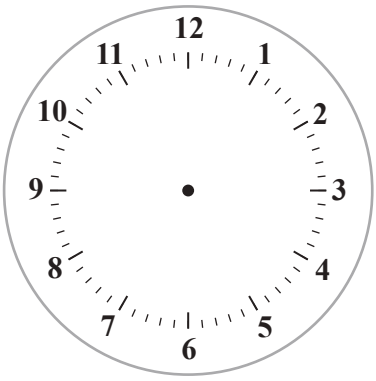

Complete the table.
You may use the clock diagrams to help you.

| Number of minutes after the last hour ($m$) | Clockwise angle between the hands in degrees |
|---|---|
| 15 | 22.5 |
| 16 | |
| 17 | |
| 18 | |
| 19 | |

[2]

**(c)** Find an expression, in terms of $m$, for the clockwise angle between the hands when the last hour is 2.00 am.

..... [2]

**4** **(a)** $h$ is the number of hours in the time.
$m$ is the number of minutes after the last hour.

Examples
At 1.30 am, $h = 1$ and $m = 30$.
At 8.45 am, $h = 8$ and $m = 45$.

Complete the table using expressions of the form $am + b$.

Use your expressions from **Question 2(c)** and **Question 3(c)**.

| | Number of hours in the time ($h$) | Clockwise angle in degrees between the hands $m$ minutes after $h$ |
|---|---|---|
| Question 2(c) | 1 | |
| Question 3(c) | 2 | |
| | 3 | |
| | 4 | |

[1]

**(b)** Find an expression, in terms of $m$ and $h$, for the clockwise angle between the hands.

..... [2]

**(c)**

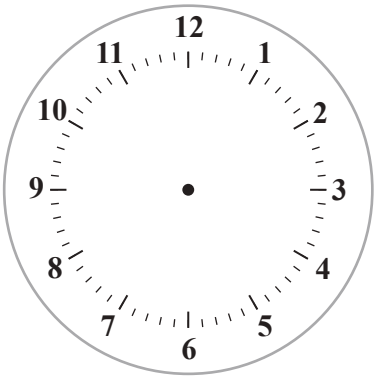

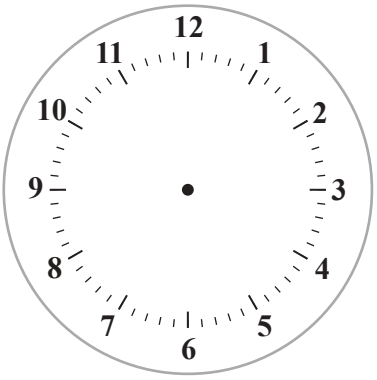

You may use the clock diagrams to help you in this part.

**(i)** Use your expression from **part (b)** to find the two angles between the hands at 10.12 am.

..... and ..... [3]

**(ii)** There are two times between 7.00 am and 8.00 am when an angle between the hands is 100°.

Find these times correct to the nearest minute.

..... and ..... [4]

## B MODELLING (QUESTIONS 5 TO 7)

### ARCHES (30 marks)

You are advised to spend no more than 50 minutes on this part.

Circumference, $C$, of circle, radius $r$. $C = 2\pi r$

This task looks at models for the lengths of arches.
An arch is the curved part of a tunnel or bridge.

**Content removed due to copyright restrictions.**

Engineers use the dimensions of an arch to calculate its strength.

In this task, each arch has:
- width $w$ metres
- height $h$ metres
- curved length $l$ metres.

**5**

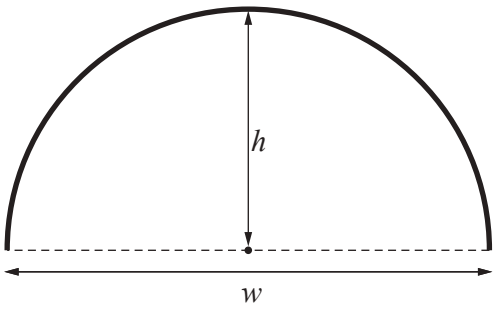

Semicircular arch model

This arch is a semicircle.
The width is 8 m.

**(a)** Write down the height of the arch.

..... [2]

**(b)** Find the curved length of the arch.
Give your answer correct to the nearest centimetre.

..... [2]

**6**

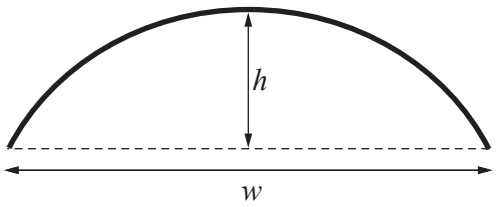

Segmental arch model

NOT TO SCALE

This arch is an arc of a circle with radius $r$ metres.
The width of the arch is 8 metres.

**(a)** The formula for the radius of the circle is

$$r = \frac{4h^2 + w^2}{8h}.$$

**(i)** Show that $r = \frac{h}{2} + \frac{8}{h}$.

[2]

**(ii)**

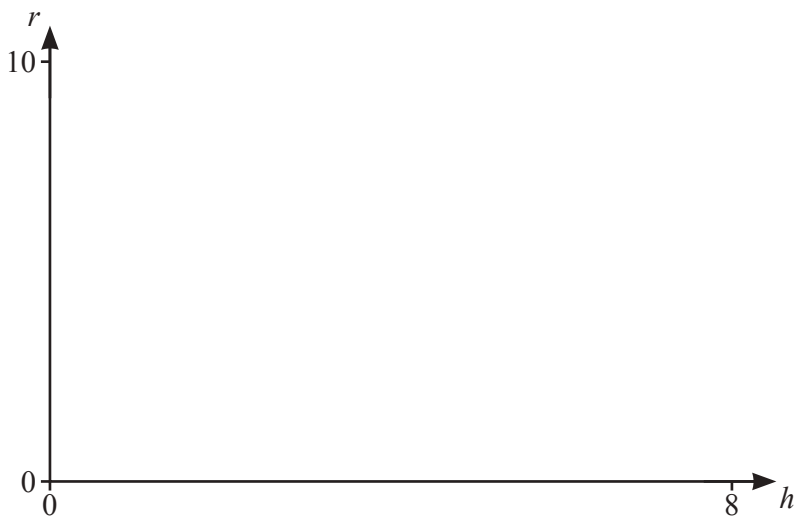

On the diagram, sketch the graph of $r$ for $0 < h \leqslant 8$.

[2]

**(iii)** Find the height that gives the minimum radius.

..... [1]

**(b)** **(i)** The height of the arch is 1 metre.

Find the radius of the arch.

..... [1]

**(ii)**

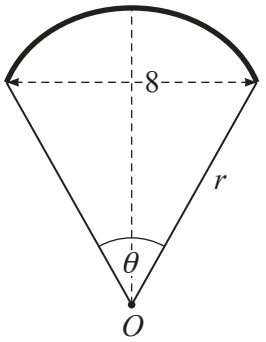


NOT TO SCALE

The angle at the centre of the circle that forms the arch is $\theta$.

Find the value of $\theta$ correct to the nearest degree.

..... [3]

**(iii)** Find the curved length of the arch.

..... [2]

**7** Lancet arch model

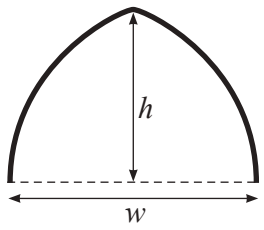


This arch is made using two equal arcs.

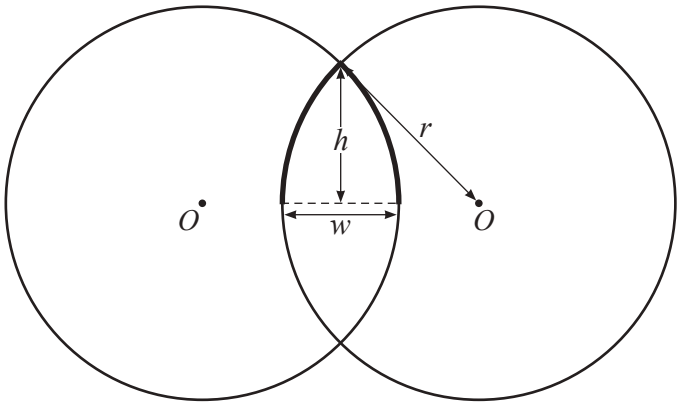


The equal arcs are parts of the circumferences of two identical circles both of radius $r$ metres.
The base of the arch is on the line joining the centres of the two circles.
The height is on the line of symmetry of the arch.

**(a)** Use Pythagoras' Theorem to show that the model for $r$ in terms of $h$ and $w$ is

$$r = \frac{h^2}{w} + \frac{w}{4}.$$

[4]

**(b)** The width of the arch is 8 metres.

**(i)** Show that $r = \frac{h^2}{8} + 2$.

[1]

**(ii)** On the diagram in **Question 6(a)(ii)**, sketch the graph of $r$ for $0 < h \leqslant 8$.

[2]

**(iii)** Find the value of $h$ and the value of $r$ when the graphs from **Question 6(a)(ii)** and **Question 7(b)(ii)** intersect.

Explain what your answers show about the shapes of the two arches at this point.

$h =$ .....

$r =$ .....

..... [3]

**(c)** The width of the lancet arch is 8 metres.
The radius is 10 metres.

**(i)** Find its height.

..... [1]

**(ii)**

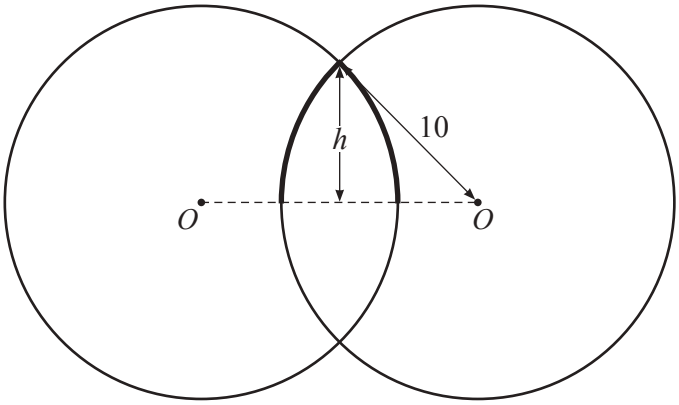


Use trigonometry to help you find the curved length of the arch.

..... [4]